Q.1
A dice is rolled three times and sum of three numbers appearing on the uppermost face is 15. The chance that the first roll was a four is

SNAP – 2009

(a) $\frac{2}{5}$ (b) $\frac{1}{5}$ (c) $\frac{1}{6}$ (d) None of these

Sol :
Ans : b
@MarkingFactors: 3 1
@SubjectId: 0
@TopicId: 0
@SubTopicId: 0
@Instruction: For the following questions answer them individually.
Q.2
A boat covers a distance of 30 kms downstream in 2 hours while it takes 6 hours to cover the same distance upstream. What is the speed of the boat in kms per hour?

SNAP – 2009

(a) 5
(b) 7.5
(c) 13
(d) 18
Sol :
Ans : e
@MarkingFactors: 3 1
@SubjectId: 0
@TopicId: 0
@SubTopicId: 0
@Instruction: For the following questions answer them individually.
Q.3
A five digit number is formed by using the digits 1, 2, 3, 4 and 5 without repetitions. What is the probability that the number is divisible by 4?

SNAP – 2009

(a) $\frac{1}{5}$ (b) $\frac{5}{6}$ (c) $\frac{4}{5}$ (d) None of these

Sol:
Ans : a
@MarkingFactors: 3 1
@SubjectId: 0
@TopicId: 0
@SubTopicId: 0
@Instruction: For the following questions answer them individually.
Q.4
If the algebraic sum of deviations of 20 observations measured from 23 is 70, mean of these observations would be

SNAP – 2009

(a) 24
(b) 25

(c) 26
(d) None of these

Sol :
Ans : d
@MarkingFactors: 3 1
@SubjectId: 0
@TopicId: 0
@SubTopicId: 0
@Instruction: For the following questions answer them individually.
Q.5
An alloy of gold and silver weighs 50 gms. It contains 80% gold. How much gold should be added to the alloy so that percentage of gold is increased to 90?

SNAP – 2009

(a) 50 gms
(b) 60 gms
(c) 30 gms
(d) 40 gms
Sol:
Ans : a
@MarkingFactors: 3 1
@SubjectId: 0
@TopicId: 0
@SubTopicId: 0
@Instruction: For the following questions answer them individually.
Q.6
Weekly incomes of two persons are in the ratio of 7 : 3 and their weekly expenses are in the ratio of 5 : 2. If each of them saves Rs. 300 per week, then the weekly income of the first person is

SNAP – 2009

(a) Rs. 7500
(b) Rs. 4500
(c) Rs. 6300
(d) Rs. 5400
Sol :
Ans : c
@MarkingFactors: 3 1
@SubjectId: 0
@TopicId: 0
@SubTopicId: 0
@Instruction: For the following questions answer them individually.
Q.7
Wheat is now being sold at Rs. 27 per kg. During last month its cost was Rs. 24 per kg. Find by how much per cent a family reduces its consumption so as to keep the expenditure fixed.

SNAP – 2009

(a) 10.2%
(b) 12.1%
(c) 12.3%

(d) 11.1%
Sol :
Ans : d
@MarkingFactors: 3 1
@SubjectId: 0
@TopicId: 0
@SubTopicId: 0
@Instruction: For the following questions answer them individually.
Q.8
There are 10 stations on a railway line. The number of different journey tickets that are required by the authorities is

SNAP – 2009

(a) 92
(b) 90
(c) 91
(d) None of these
Sol :
Ans : b
@MarkingFactors: 3 1
@SubjectId: 0
@TopicId: 0
@SubTopicId: 0
@Instruction: For the following questions answer them individually.
Q.9
The radius of circle is so increased that its circumference increased by 5%. The area of the circle then increases by

SNAP – 2009

(a) 12.5%
(b) 10.25%
(c) 10.5%
(d) 11.25%
Sol :
Ans : b
@MarkingFactors: 3 1
@SubjectId: 0
@TopicId: 0
@SubTopicId: 0
@Instruction: For the following questions answer them individually.
Q.10
In how many ways can the letters of the word ABACUS be rearranged such that the vowels always appear together?

SNAP – 2009

(a) $\frac{6!}{2!}$ (b) 3! * 3! (c) $\frac{(3!*3!)}{2!}$ (d) $\frac{(4!*3!)}{2!}$

Sol :
Ans : d
@MarkingFactors: 3 1
@SubjectId: 0
@TopicId: 0

@SubTopicId: 0
@Instruction: For the following questions answer them individually.
Q.11
In 4 years, Rs. 6000 amounts to Rs. 8000. In what time at the same rate will Rs. 525 amount to Rs. 700?

SNAP – 2009

(a) 2 years
(b) 3 years
(c) 4 years
(d) 5 years
Sol :
Ans : c
@MarkingFactors: 3 1
@SubjectId: 0
@TopicId: 0
@SubTopicId: 0
@Instruction: For the following questions answer them individually.
Q.12
What fraction of the total money did T have at the beginning of the game?

SNAP – 2009

(a) $\frac{1}{3}$ (b) $\frac{1}{8}$ (c) $\frac{2}{9}$ (d) $\frac{1}{5}$
Sol :
Ans : d
@MarkingFactors: 3 1
@SubjectId: 0
@TopicId: 0
@SubTopicId: 0
@Instruction: For the following questions answer them individually.
Q.13
What fraction of the total money did J win/lose?

SNAP – 2009

(a) Won $\frac{1}{12}$ (b) Lost $\frac{1}{6}$ (c) Lost $\frac{1}{3}$ (d) Won $\frac{1}{5}$
Sol :
Ans : a
@MarkingFactors: 3 1
@SubjectId: 0
@TopicId: 0
@SubTopicId: 0
@Instruction: For the following questions answer them individually.
Q.14
What amount did B start with?

SNAP – 2009

(a) Rs. 575
(b) Rs. 375
(c) Rs. 825
(d) Rs. 275
Sol :

Ans : c
@MarkingFactors: 3 1
@SubjectId: 0
@TopicId: 0
@SubTopicId: 0
@Instruction: For the following questions answer them individually.
Q.15
If a and b are negative, and c is positive, which of the following statement/s is/are true?
(I) a – b < a – c
(II) if a < b, then $\frac{a}{c} < \frac{b}{c}$
(III) $\frac{a}{b} < \frac{a}{c}$

SNAP – 2009

(a) I Only
(b) II Only
(c) III Only
(d) II and III Only
Sol :
Ans : d
@MarkingFactors: 3 1
@SubjectId: 0
@TopicId: 0
@SubTopicId: 0
@Instruction: For the following questions answer them individually.
Q.16
The diagonal of a square is $4\sqrt{2}$ cm. The diagonal of another square whose area is double that of the first square is

SNAP – 2009

(a) 8 cm (b) $8\sqrt{2}$ cm (c) $4\sqrt{2}$ cm (d) 16 cm
Sol :
Ans : a
@MarkingFactors: 3 1
@SubjectId: 0
@TopicId: 0
@SubTopicId: 0
@Instruction: For the following questions answer them individually.
Q.17
The maximum length of a pencil that can be kept in a rectangular box of dimensions 8 cm x 6 cm x 2 cm, is

SNAP – 2009

(a) $2\sqrt{13}$ cm (b) $2\sqrt{14}$ cm (c) $2\sqrt{26}$ cm (d) $10\sqrt{2}$ cm
Sol :
Ans : c
@MarkingFactors: 3 1
@SubjectId: 0
@TopicId: 0
@SubTopicId: 0

@Instruction: For the following questions answer them individually.
Q.18
The number of people (in lakhs) who read at least one newspaper is

SNAP – 2009

(a) 4.7
(b) 11.9
(c) 17.4
(d) 23.4
Sol :
Ans : c
@MarkingFactors: 3 1
@SubjectId: 0
@TopicId: 0
@SubTopicId: 0
@Instruction: Answer the questions based on the information given below

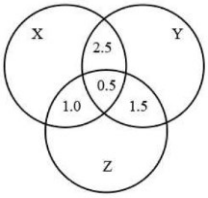

The Venn diagram given below shows the estimated readership of 3 daily newspapers (X, Y & Z) in a city. The total readership and advertising cost for each of these papers is as below

Newspapers	Readership (lakhs)	Advertising cost (Rs. per sq. cm)
X	8.7	6000
Y	9.1	6500
Z	5.6	5000

The total population of the city is estimated to be 14 million. The common readership (in lakhs) is indicated in the given Venn diagram

Q.19
The number of people (in lakhs) who read only one newspaper is

SNAP – 2009

(a) 4.7
(b) 11.9
(c) 17.4
(d) 23.4
Sol:
Ans : b
@MarkingFactors: 3 1
@SubjectId: 0
@TopicId: 0
@SubTopicId: 0
@Instruction: Answer the questions based on the information given below

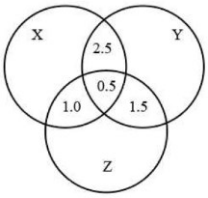

The Venn diagram given below shows the estimated readership of 3 daily newspapers (X, Y & Z) in a city. The total readership and advertising cost for each of these papers is as below

Newspapers	Readership (lakhs)	Advertising cost (Rs. per sq. cm)
X	8.7	6000
Y	9.1	6500
Z	5.6	5000

The total population of the city is estimated to be 14 million. The common readership (in lakhs) is indicated in the given Venn diagram

Q.20

Sonali invests 15% of her monthly salary in insurance policies. She spends 55% of her monthly salary in shopping and on household expenses. She saves the remaining amount of Rs. 12,750. What is Sonali's monthly income?

SNAP – 2009

(a) Rs. 42,500
(b) Rs. 38,800
(c) Rs. 40,000
(d) Rs. 35,500
Sol:
Ans : a
@MarkingFactors: 3 1
@SubjectId: 0
@TopicId: 0
@SubTopicId: 0
@Instruction: For the following questions answer them individually

Q.21

How many kgs of tea worth Rs. 25 per kg must be blended with 30 kgs of tea worth Rs. 30 per kg so that by selling the blended variety at Rs. 30 per kg there should be a gain of 10%?

SNAP – 2009

(a) 36 kgs
(b) 40 kgs
(c) 32 kgs
(d) 42 kgs
Sol :
Ans : a
@MarkingFactors: 3 1
@SubjectId: 0
@TopicId: 0
@SubTopicId: 0
@Instruction: For the following questions answer them individually

Q.22

In an examination, out of 80 students 85% of the girls and 70% of the boys passed. How many boys appeared in the examination if total pass percentage was 75%?

SNAP – 2009

(a) 370
(b) 340

(c) 320
(d) 360
Sol :
Ans : e
@MarkingFactors: 3 1
@SubjectId: 0
@TopicId: 0
@SubTopicId: 0
@Instruction: For the following questions answer them individually
Q.23
300 gms of salt solution has 40% salt in it. How much salt should be added to make it 50% in the solution?

SNAP – 2009

(a) 40 gms
(b) 60 gms
(c) 70 gms
(d) 80 gms
Sol:
Ans : b
@MarkingFactors: 3 1
@SubjectId: 0
@TopicId: 0
@SubTopicId: 0
@Instruction: For the following questions answer them individually
Q.24

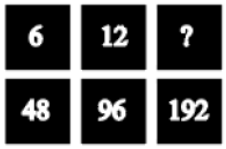

What number should replace the question mark in the image below?

SNAP – 2009

(a) 18
(b) 20
(c) 22
(d) 24
Sol :
Ans : d
@MarkingFactors: 3 1
@SubjectId: 0
@TopicId: 0
@SubTopicId: 0
@Instruction: For the following questions answer them individually
Q.25

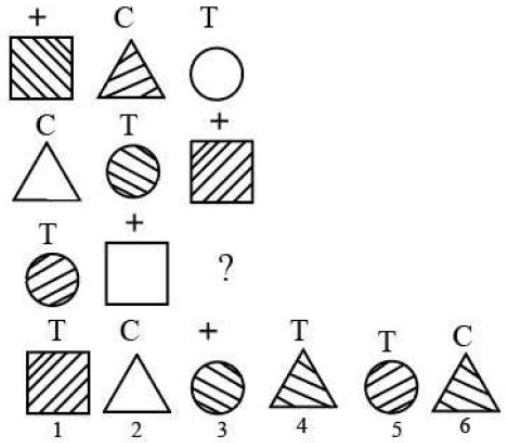

What image from bottom row should replace the question mark?

SNAP – 2009

(a) 4
(b) 6
(c) 1
(d) none
Sol :
Ans : b
@MarkingFactors: 3 1
@SubjectId: 0
@TopicId: 0
@SubTopicId: 0
@Instruction: For the following questions answer them individually
Q.26
A five-digit number divisible by 3 is to be formed using numerical 0, 1, 2, 3, 4 and 5 without repetition. The total number of ways this can be done is:

SNAP – 2009

(a) 122
(b) 210
(c) 216
(d) 217
Sol :
Ans : c
@MarkingFactors: 3 1
@SubjectId: 0
@TopicId: 0
@SubTopicId: 0
@Instruction: For the following questions answer them individually
Q.27
A contract is to be completed in 50 days and 105 men were set to work, each working 8 hours a day. After 25 days, $\frac{2}{5}th$ of the work is finished. How many additional men be employed so that the work may be completed on time, each man now working 9 hours a day?

SNAP – 2009

(a) 34
(b) 36
(c) 35

(d) 37
Sol :
Ans : c
@MarkingFactors: 3 1
@SubjectId: 0
@TopicId: 0
@SubTopicId: 0
@Instruction: For the following questions answer them individually

Q.28
A can built up a structure in 8 days and B can break it in 3 days. A has worked for 4 days and then B joined to work with A for another 2 days only. In how many days will A alone build up the remaining part of the structure?

SNAP – 2009

(a) 10 days
(b) 9 days
(c) 12 days
(d) None of these
Sol :
Ans : d
@MarkingFactors: 3 1
@SubjectId: 0
@TopicId: 0
@SubTopicId: 0
@Instruction: For the following questions answer them individually
Q.29
The first two terms of a geometric progression add up to 12. The sum of the third and the fourth terms is 48. If the terms of the geometric progression are alternately positive and negative, then the first term is

SNAP – 2009

(a) -2
(b) -4
(c) -12
(d) 8
Sol:
Ans : c
@MarkingFactors: 3 1
@SubjectId: 0
@TopicId: 0
@SubTopicId: 0
@Instruction: For the following questions answer them individually
Q.30
The mean of the numbers a, b, 8, 5, 10 is 6 and the variance is 6.80. Then which one of the following gives possible values of a and b?

SNAP – 2009

(a) $a = 0, b = 7$
(b) $a = 5, b = 2$
(c) $a = 3, b = 4$
(d) $a = 2, b = 4$

Sol :
Ans : c
@MarkingFactors: 3 1
@SubjectId: 0
@TopicId: 0
@SubTopicId: 0
@Instruction: For the following questions answer them individually
Q.31
An agent sells goods of value of Rs. 15,000. The commission which he receives at the ratio of is

SNAP – 2009

(a) Rs. 1875
(b) Rs. 2125
(c) Rs. 2000
(d) Rs. 2700
Sol:
Ans : a
@MarkingFactors: 3 1
@SubjectId: 0
@TopicId: 0
@SubTopicId: 0
@Instruction: For the following questions answer them individually
Q.32
An agent sells goods of value of Rs. 15,000. The commission which he receives at the ratio of $12\frac{1}{2}\%$ is

SNAP – 2009

(a) Rs. 1875
(b) Rs. 2125
(c) Rs. 2000
(d) Rs. 2700
Sol :
Ans : a
@MarkingFactors: 3 1
@SubjectId: 0
@TopicId: 0
@SubTopicId: 0
@Instruction: For the following questions answer them individually
Q.32
$\sqrt{110.25} \times \sqrt{0.01} \div \sqrt{0.00025} - \sqrt{420.25}$ equal to

SNAP – 2009

(a) 0.75
(b) 0.50
(c) 0.64
(d) 0.73
Sol :
Ans : b
@MarkingFactors: 3 1
@SubjectId: 0

@TopicId: 0
@SubTopicId: 0
@Instruction: For the following questions answer them individually
Q.33
What percentage of respondents under 31 indicated that Blues is their favourite style of music?

SNAP – 2009

(a) 7.1
(b) 7.6
(c) 8.3
(d) 14.1
Sol :
Ans : b
@MarkingFactors: 3 1
@SubjectId: 0
@TopicId: 0
@SubTopicId: 0
@Instruction: For the following questions answer them individually
Q.34
What percentage of respondents aged 21-30 indicated a favourite style other than Rock music?

SNAP – 2009

(a) 64%
(b) 60%
(c) 75%
(d) 36%
Sol :
Ans : a
@MarkingFactors: 3 1
@SubjectId: 0
@TopicId: 0
@SubTopicId: 0
@Instruction: For the following questions answer them individually
Q.35
What percentage of the total sample indicated that Jazz is their favourite style of music?

SNAP – 2009

(a) 6%
(b) 8%
(c) 22%
(d) 12%
Sol :
Ans : d
@MarkingFactors: 3 1
@SubjectId: 0
@TopicId: 0
@SubTopicId: 0
@Instruction: For the following questions answer them individually
Q.36
What percentage of students in the Arts faculty are non-US students?

SNAP – 2009

(a) 14%
(b) 9%
(c) 30%
(d) 11%
Sol :
Ans : d
@MarkingFactors: 3 1
@SubjectId: 0
@TopicId: 0
@SubTopicId: 0
@Instruction: For the following questions answer them individually
Q.37
How many students are there in the Engineering faculty?

SNAP – 2009

(a) 420
(b) 410
(c) 390
(d) 440
Sol :
Ans : b
@MarkingFactors: 3 1
@SubjectId: 0
@TopicId: 0
@SubTopicId: 0
@Instruction: For the following questions answer them individually
Q.38
How many students are there at the University?

SNAP – 2009

(a) 4650
(b) 4560
(c) 4640
(d) 4450
Sol :
Ans : b
@MarkingFactors: 3 1
@SubjectId: 0
@TopicId: 0
@SubTopicId: 0
@Instruction: For the following questions answer them individually
Q.39
If six percent of Science students are Asian. How many Asian students are studying Science?

SNAP – 2009

(a) 48
(b) 66
(c) 120
(d) 57
Sol :

Ans : d
@MarkingFactors: 3 1
@SubjectId: 0
@TopicId: 0
@SubTopicId: 0
@Instruction: For the following questions answer them individually
Q.40
There are 34 European medical students. What percentage of the faculty does this represent?

SNAP – 2009

(a) 14%
(b) 18%
(c) 16%
(d) 15%
Sol :
Ans : d
@MarkingFactors: 3 1
@SubjectId: 0
@TopicId: 0
@SubTopicId: 0
@Instruction: For the following questions answer them individually
Q.41
There are 3 societies A, B, C having some tractors each. A gives B and C as many tractors as they already have. After some days B gives A and C as many tractors as they have. After some days C gives A and B as many tractors as they have. Finally each has 24 tractors. What is the original No. of tractors each had in the beginning?

SNAP – 2009

(a) A-29, B-21, C-12
(b) A-39, B-21, C-12
(c) A-21, B-12, C-29
(d) A-21, B-12, C-39
Sol :
Ans : b
@MarkingFactors: 3 1
@SubjectId: 0
@TopicId: 0
@SubTopicId: 0
@Instruction: For the following questions answer them individually
Q.42
Although most of the fastest growing jobs in today's economy will require a college degree, many of the new jobs being created from home health aide to desktop publisher require knowledge other than gained from earning a degree. For workers in those jobs, good basic skills in reading, communication, and mathematics play an important role in getting a job and developing a career.
From the information given above it can be validly concluded that, in today's economy

SNAP – 2009

(a) skills in reading, communication and mathematics play an important role in developing a career as a desktop publisher.

(b) the majority of the new jobs being created require knowledge other than that gained from earning a college degree
(c) a job as a home health aide will rely more on communication skills than on basic skills in reading and mathematics
(d) if a job is one of the fastest growing jobs, it will require a college degree.
Sol :
Ans : a
@MarkingFactors: 3 1
@SubjectId: 0
@TopicId: 0
@SubTopicId: 0
@Instruction: For the following questions answer them individually
Q.43
According to the National Agricultural Aviation Society (NAAS), without the use of crop protection products to control insects, weeds, and diseases, crop yields per acre will drop by more than 50 percent. The first aerial application of insecticide occurred in 1921, and it was a huge success. By contrast, in today's economy all aircraft that are classified as aerial applicators do more than just apply insecticide; today, they also spread sees and apply fertilizer. From the information given above it CANNOT be validly concluded that

SNAP – 2009

(a) according to the NAAS, if crop yields per acre never drop by more than 50 percent, then crop protection products have been used to control insects, weeds, and diseases.
(b) in today's economy any aircraft that cannot be used to apply fertilizer cannot be classified as an aerial applicator
(c) in today's economy, if an aerial applicator is used, then it will be able to spread seed and to apply fertilizer
(d) according to the NAAS, if crop yields per acre drop by more than 50 percent, then crop protection products have not been used to control insects, weeds, and diseases.
Sol :
Ans : d
@MarkingFactors: 3 1
@SubjectId: 0
@TopicId: 0
@SubTopicId: 0
@Instruction: For the following questions answer them individually
Q.44
Lou observes that if flight 409 is cancelled, then the manager could not possibly arrive in time for the meeting. But the flight was not cancelled. Therefore, Lou concludes, the manager will certainly be on time. Evelyn replies that even if Lou's premises true, his argument is fallacious. And therefore, she adds, the manager will not arrive on time after all.
Which of the following is the strongest thing that we can properly say about this discussion?

SNAP – 2009

(a) Evelyn is mistaken in thinking Lou's argument to be fallacious, and so her own conclusion is unwarranted.
(b) Evelyn is right about Lou's argument, but nevertheless her own conclusion is unwarranted.
(c) Since Evelyn is right about Lou's argument, her own conclusion is well supported.

(d) Since Evelyn is mistaken about Lou's argument, her own conclusion must be false.
Sol :
Ans : b
@MarkingFactors: 3 1
@SubjectId: 0
@TopicId: 0
@SubTopicId: 0
@Instruction: For the following questions answer them individually
Q.45
Cars are safer than planes. Fifty percent of plane accidents result in death, while only one percent of car accidents result in death.
Which of the following, if true, would most seriously weaken the argument above?

SNAP – 2009

(a) Planers are inspected more often than cars.
(b) The number of car accidents is several hundred thousand times higher than the number of plane accidents.
(c) Pilots never fly under the influence of alcohol, while car drivers often do.
(d) Plane accidents are usually the fault of air traffic controllers, not pilots.
Sol :
Ans: b
@MarkingFactors: 3 1
@SubjectId: 0
@TopicId: 0
@SubTopicId: 0
@Instruction: For the following questions answer them individually
Q.46
Which industry /industries contribute /contributes to company S?

SNAP – 2009

(a) Industry A and B only
(b) B and C only
(c) A and C only
(d) B only
Sol :
Ans : b
@MarkingFactors: 3 1
@SubjectId: 0
@TopicId: 0
@SubTopicId: 0

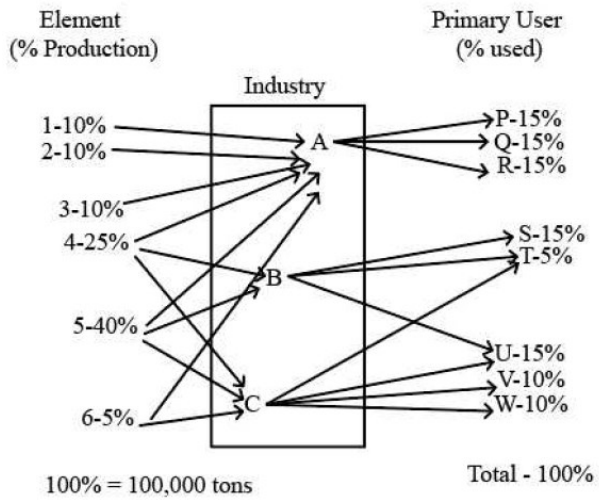

@Instruction: Refer to the chart below showing annual production and answer the questions that follow.

Q.47
Industry B processes what percentage of the total production of listed elements?

SNAP – 2009

(a) 25%
(b) 65%
(c) 40%
(d) Cannot be determined
Sol :
Ans : d
@MarkingFactors: 3 1
@SubjectId: 0
@TopicId: 0
@SubTopicId: 0

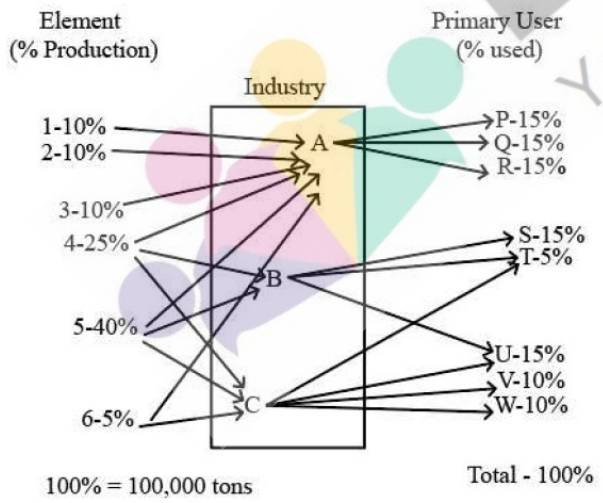

@Instruction: Refer to the chart below showing annual production and answer the questions that follow.

Q.48

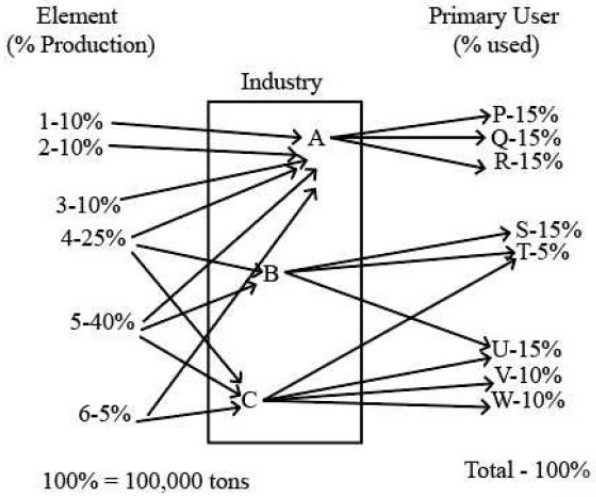

Of the listed elements processed by the Industry A, how many tons are produced annually?

SNAP – 2009

(a) 30,000
(b) 50,000

(c) 1,00,000
(d) 55,000
Sol :
Ans : c
@MarkingFactors: 3 1
@SubjectId: 0
@TopicId: 0
@SubTopicId: 0
@Instruction: Refer to the chart below showing annual production and answer the questions that follow.

Q.49
I : Increase : : Descend : II
I. (A) Grow (B) Ascend (C) Rise (D) Price
II. (P) Reduce (Q) Down (R) Decrease (S) Mountain

SNAP – 2009

(a) AR
(b) RB
(c) CP
(d) DQ
Sol :
Ans : b
@MarkingFactors: 3 1
@SubjectId: 0
@TopicId: 0
@SubTopicId: 0
@Instruction: In each of the following questions there are two blanks marked I & II. The words to fill in these blanks are given against I as (A, B, C, D) and II as (P, Q, R, S) RESPECTIVELY. The right words to fill in these blanks are given as four alternatives. The words on either side of the sign (::) have a similar relationship. That alternative which signifies this relationship is your answer.
Q.50
Modern : I : : II : Old
I. (A) Ancient (B) Death (C) Famous (D) Civilization
II. (P) Industrialisation (Q) Young (R) Fashion (S) Western

SNAP – 2009

(a) AQ

(b) AS
(c) BP
(d) CR
Sol :
Ans : a
@MarkingFactors: 3 1
@SubjectId: 0
@TopicId: 0
@SubTopicId: 0
@Instruction: In each of the following questions there are two blanks marked I & II. The words to fill in these blanks are given against I as (A, B, C, D) and II as (P, Q, R, S) RESPECTIVELY. The right words to fill in these blanks are given as four alternatives. The words on either side of the sign (::) have a similar relationship. That alternative which signifies this relationship is your answer.
Q.51
Part : I :: Class : II
I. (A) Section (B) Whole (C) School (D) Students
II. (P) Student (Q) School (R) Teachers (S) Room

SNAP – 2009

(a) AR
(b) BQ
(c) CP
(d) DS
Sol :
Ans : b
@MarkingFactors: 3 1
@SubjectId: 0
@TopicId: 0
@SubTopicId: 0
@Instruction: In each of the following questions there are two blanks marked I & II. The words to fill in these blanks are given against I as (A, B, C, D) and II as (P, Q, R, S) RESPECTIVELY. The right words to fill in these blanks are given as four alternatives. The words on either side of the sign (::) have a similar relationship. That alternative which signifies this relationship is your answer.
Q.52
Summit: Apex :: I: II
I. (A) beautiful (B) Picture (C) Attractive (D) Enhancing
II. (P) Comfortable (Q) Pretty (R) Healthy (S) Brave

SNAP – 2009

(a) AQ
(b) BP
(c) DS
(d) CR
Sol :
Ans : a
@MarkingFactors: 3 1
@SubjectId: 0
@TopicId: 0
@SubTopicId: 0

@Instruction: In each of the following questions there are two blanks marked I & II. The words to fill in these blanks are given against I as (A, B, C, D) and II as (P, Q, R, S) RESPECTIVELY. The right words to fill in these blanks are given as four alternatives. The words on either side of the sign (::) have a similar relationship. That alternative which signifies this relationship is your answer.
Q.53
If in a certain code BEAUTIFUL is coded as 573041208, BUTTER as 504479, how is FUTURE coded in that code?

SNAP – 2009

(a) 201497
(b) 204097
(c) 704092
(d) 204079
Sol :
Ans : b
@MarkingFactors: 3 1
@SubjectId: 0
@TopicId: 0
@SubTopicId: 0
@Instruction: For the following questions answer them individually
Q.54
How many Mondays are there in particular month of a particular year if the month ends on Wednesday?

SNAP – 2009

(a) 4
(b) 5
(c) 3
(d) Cannot be specified
Sol :
Ans : d
@MarkingFactors: 3 1
@SubjectId: 0
@TopicId: 0
@SubTopicId: 0
@Instruction: For the following questions answer them individually
Q.55

17	102	12
15	?	10

SNAP – 2009

(a) 211
(b) 75
(c) 125
(d) 117
Sol :
Ans : b
@MarkingFactors: 3 1
@SubjectId: 0
@TopicId: 0

@SubTopicId: 0
@Instruction: There are two rows of numbers in each question. The upper row is complete and in the lower row one number is missing. Find a suitable number to fill the blank space so that the symmetry with the upper row is maintained.
Q.56

12	336	14
15	?	16

SNAP – 2009

(a) 220
(b) 480
(c) 125
(d) 450
Sol :
Ans : b
@MarkingFactors: 3 1
@SubjectId: 0
@TopicId: 0
@SubTopicId: 0
@Instruction: There are two rows of numbers in each question. The upper row is complete and in the lower row one number is missing. Find a suitable number to fill the blank space so that the symmetry with the upper row is maintained.
Q.57
If F and B are in one boat, which of the following statements is true?

SNAP – 2009

(a) G is in the other boat
(b) D is in the other boat
(c) C is in the other boat
(d) E is with F and B in one boat
Sol :
Ans : a
@MarkingFactors: 3 1
@SubjectId: 0
@TopicId: 0
@SubTopicId: 0
@Instruction: Seven People A, B, C, D, E, F, G are planning to enjoy boating. There are only two boats, and the following conditions are to be kept in mind.
(I) A will go in the same boat in which E is to go.
(II) F cannot go in the same boat in which C is, unless D is also accompanying.
(III) Neither B nor C can be given the boat in which G is.
(IV) The maximum number of persons in one boat can be four only.
Q.58
If E gets the boat with F, which of the following is the complete and accurate list of the people who must be sitting in other boat?

SNAP – 2009

(a) F and E
(b) G and A
(c) D and A
(d) C, D and B
Sol :

Ans : d
@MarkingFactors: 3 1
@SubjectId: 0
@TopicId: 0
@SubTopicId: 0
@Instruction: Seven People A, B, C, D, E, F, G are planning to enjoy boating. There are only two boats, and the following conditions are to be kept in mind.
(I) A will go in the same boat in which E is to go.
(II) F cannot go in the same boat in which C is, unless D is also accompanying.
(III) Neither B nor C can be given the boat in which G is.
(IV) The maximum number of persons in one boat can be four only.
Q.59

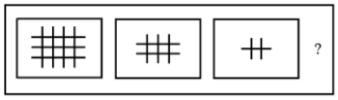

SNAP – 2009

A 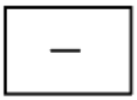

B 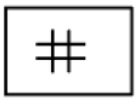

C 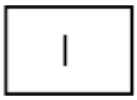

D 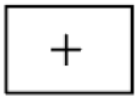

Sol :
Ans : c
@MarkingFactors: 3 1
@SubjectId: 0
@TopicId: 0
@SubTopicId: 0
@Instruction: A series of figures has been shown on the left. Find the figure in the place of ? from the figures on the right.
Q. 60

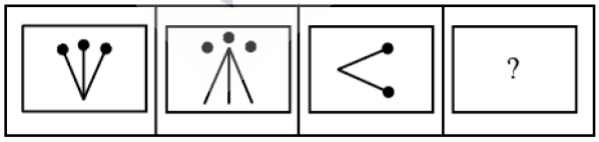

SNAP – 2009

A 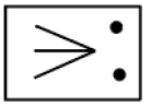

B 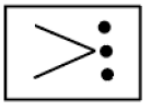

C 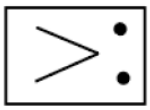

D 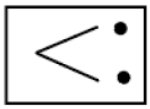

Sol :
Ans : c
@MarkingFactors: 3 1
@SubjectId: 0
@TopicId: 0
@SubTopicId: 0
@Instruction: A series of figures has been shown on the left. Find the figure in the place of ? from the figures on the right.
Q.61
Complete the following series.
(GMSY, IOVA, KQWC, ?)

SNAP – 2009

(a) MSYE
(b) NSYE
(c) MYTE
(d) MSYF
Sol :
Ans : a
@MarkingFactors: 3 1
@SubjectId: 0
@TopicId: 0
@SubTopicId: 0
@Instruction: For the following questions answer them individually
Q.62
If Mohan made STD calls (within 100 kms) for 30 min and spent 100 min on local calls with 30% on landline, 40% in GSM and 30% on Airtel, and Rohan spent 18 min on STD within 150 Kms and spent 120 mins on local calls with 30%, 40% and 30% on GSM, landline and Airtel respectively, then who spent more?

SNAP – 2009

(a) Mohan
(b) Rohan
(c) Both spent the same amount.
(d) Cannot be determined.
Sol :
Ans : b

@MarkingFactors: 3 1
@SubjectId: 0
@TopicId: 0
@SubTopicId: 0
@Instruction: Following is a new plan called 'Airtel One', introduced by Airtel (GSM service Provider) for its post-paid customers.

Pulse Rate	60 Secs		
Price of Plan	Rs. 99		
Free Airtime on Plan	Nil		
Incoming Calls (Rs.)	Free		
Outgoing Calls (Rs./minute)	Airtel	GSM/CDMA (10 Digit)	Landline/WLL
LOCAL RATES	Rs. 1	Rs. 1	Rs. 2
STD RATES			
50-200 KM	Rs. 1.50	Rs. 1.50	Rs. 2
200-500 KM	Rs. 1.50	Rs. 2.50	Rs. 2.50
500+ KM	Rs. 1.50	Rs. 3.00	Rs. 3.50
ISD			
USA, Canada, Europe(Fixed Line)	Rs. 7		
Gulf, Europe(Mobile)SAA RC	Rs. 10		
Rest of the world	Rs. 40		
SMS			
Local	Rs. 1.50		
National	Rs. 2.00		
International	Rs. 5.00		
Value Added Service(Rs.)	Rs. 3.00 and Rs. 6.00 Depending on the service		
Monthly bill = Call charges + SMS charges + Price of Plan			

Q.63
A new SMS scheme was introduced @60p/local SMS, with an additional monthly charge of Rs. 35. Who will not benefit from the scheme? A Person sending

SNAP – 2009

(a) 38 local SMS a month
(b) 40 local SMS a month
(c) 60 local SMS a month
(d) 59 local SMS a month
Sol :
Ans : a
@MarkingFactors: 3 1
@SubjectId: 0
@TopicId: 0
@SubTopicId: 0
@Instruction: Following is a new plan called 'Airtel One', introduced by Airtel (GSM service Provider) for its post-paid customers.

Pulse Rate	60 Secs		
Price of Plan	Rs. 99		
Free Airtime on Plan	Nil		
Incoming Calls (Rs.)	Free		
Outgoing Calls (Rs./minute)	Airtel	GSM/CDMA (10 Digit)	Landline/WLL
LOCAL RATES	Rs. 1	Rs. 1	Rs. 2
STD RATES			
50-200 KM	Rs. 1.50	Rs. 1.50	Rs. 2
200-500 KM	Rs. 1.50	Rs. 2.50	Rs. 2.50
500+ KM	Rs. 1.50	Rs. 3.00	Rs. 3.50
ISD			
USA, Canada, Europe(Fixed Line)	Rs. 7		
Gulf, Europe(Mobile)SAARC	Rs. 10		
Rest of the world	Rs. 40		
SMS			
Local	Rs. 1.50		
National	Rs. 2.00		
International	Rs. 5.00		
Value Added Service(Rs.)	Rs. 3.00 and Rs. 6.00 Depending on the service		
Monthly bill = Call charges + SMS charges + Price of Plan			

Q.64

A bill of Rs 199/Month is definitely not possible when you make only

SNAP – 2009

(a) 30 calls to Airtel on STD (500+Kms) and 55 local calls in a month

(b) 16 calls to Airtel on STD (15 Kms and 76 local calls in a month)

(c) 10 STD calls (250 Kms) each to Airtel, GSM and landline respectively and 30 locals in a month

(d) 8, 4 and 7 calls to Airtel, GSM and landline respectively on STD (500+Kms) and 55 local calls in a month

Sol :

Ans : d

@MarkingFactors: 3 1

@SubjectId: 0

@TopicId: 0

@SubTopicId: 0

@Instruction: Following is a new plan called 'Airtel One', introduced by Airtel (GSM service Provider) for its post-paid customers.

Pulse Rate	60 Secs		
Price of Plan	Rs. 99		
Free Airtime on Plan	Nil		
Incoming Calls (Rs.)	Free		
Outgoing Calls (Rs./minute)	Airtel	GSM/CDMA (10 Digit)	Landline/WLL
LOCAL RATES	Rs. 1	Rs. 1	Rs. 2
STD RATES			
50-200 KM	Rs. 1.50	Rs. 1.50	Rs. 2
200-500 KM	Rs. 1.50	Rs. 2.50	Rs. 2.50
500+ KM	Rs. 1.50	Rs. 3.00	Rs. 3.50
ISD			
USA, Canada, Europe(Fixed Line)	Rs. 7		
Gulf, Europe(Mobile)SAARC	Rs. 10		
Rest of the world	Rs. 40		
SMS			
Local	Rs. 1.50		
National	Rs. 2.00		
International	Rs. 5.00		
Value Added Service(Rs.)	Rs. 3.00 and Rs. 6.00 Depending on the service		
Monthly bill = Call charges + SMS charges + Price of Plan			

Q.65

A person makes 12 minutes of ISD calls in a month. If 80% of his ISD bill came from calling the rest of the world, then the ISD calls for the minimum duration were made to which of the following group of countries?

SNAP – 2009

(a) USA, Canada, Europe (Fixed Line)
(b) Gulf, Europe (Mobile), SAARC
(c) Rest of the world
(d) Cannot be determined.

Sol :

Ans : d

@MarkingFactors: 3 1

@SubjectId: 0

@TopicId: 0

@SubTopicId: 0

@Instruction: Following is a new plan called 'Airtel One', introduced by Airtel (GSM service Provider) for its post-paid customers.

Pulse Rate	60 Secs		
Price of Plan	Rs. 99		
Free Airtime on Plan	Nil		
Incoming Calls (Rs.)	Free		
Outgoing Calls (Rs./minute)	Airtel	GSM/CDMA (10 Digit)	Landline/WLL
LOCAL RATES	Rs. 1	Rs. 1	Rs. 2
STD RATES			
50-200 KM	Rs. 1.50	Rs. 1.50	Rs. 2
200-500 KM	Rs. 1.50	Rs. 2.50	Rs. 2.50
500+ KM	Rs. 1.50	Rs. 3.00	Rs. 3.50
ISD			
USA, Canada, Europe(Fixed Line)	Rs. 7		
Gulf, Europe(Mobile)SAARC	Rs. 10		
Rest of the world	Rs. 40		
SMS			
Local	Rs. 1.50		
National	Rs. 2.00		
International	Rs. 5.00		
Value Added Service(Rs.)	Rs. 3.00 and Rs. 6.00 Depending on the service		
Monthly bill = Call charges + SMS charges + Price of Plan			

Q.66

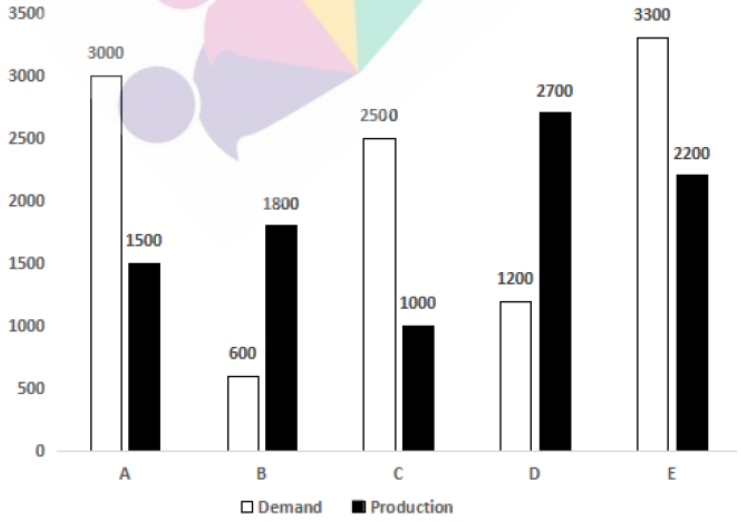

What is the difference between the average demand and the average production of the five companies taken together?

SNAP – 2009

(a) 1400
(b) 400
(c) 280
(d) 138

Sol :

Ans : c

@MarkingFactors: 3 1

@SubjectId: 0

@TopicId: 0

@SubTopicId: 0

@Instruction: These questions are based on the graph which shows the demand and production statistics of 5 T.V. companies

Q.67

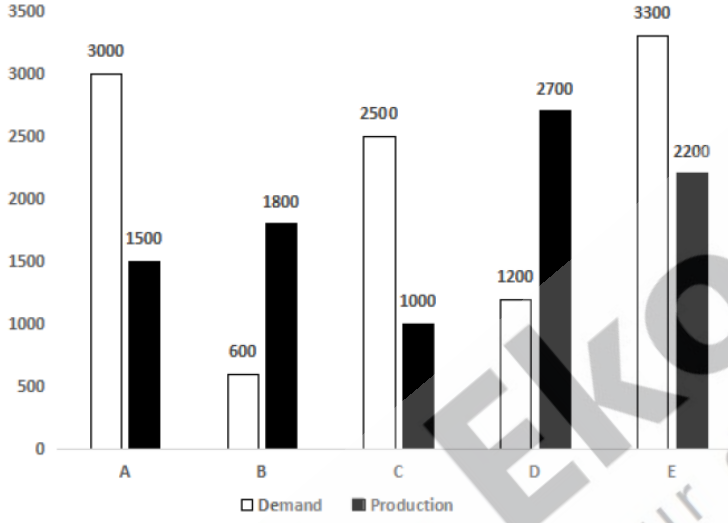

The production of the company D is how many times of the production of the company A?

SNAP – 2009

(a) 1.8
(b) 1.5
(c) 2.5
(d) 1.11
Sol :
Ans : a
@MarkingFactors: 3 1
@SubjectId: 0
@TopicId: 0
@SubTopicId: 0
@Instruction: These questions are based on the graph which shows the demand and production statistics of 5 T.V. companies

Q.68

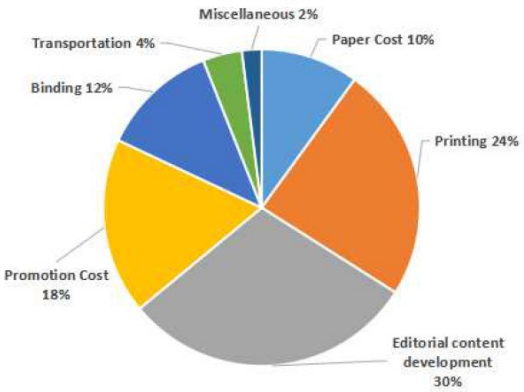

What is the angle for the sector representing paper cost?

SNAP – 2009

(a) 10 degrees
(b) 36 degrees
(c) 23.5 degrees
(d) 45 degrees
Sol :
Ans : b
@MarkingFactors: 3 1
@SubjectId: 0
@TopicId: 0
@SubTopicId: 0
@Instruction: The following questions are based on the pie-chart given below which gives the expenditure incurred in printing a magazine:

Q.69

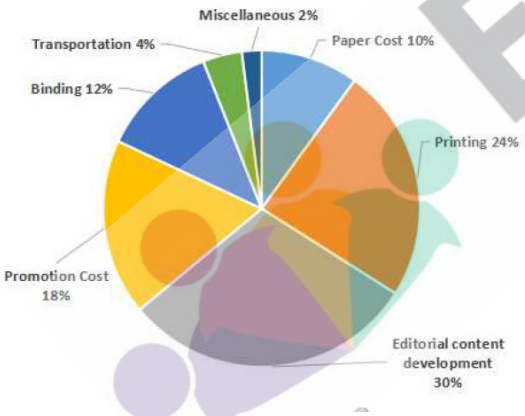

For a given issue of the magazine, the 2% of the cost is Rs. 2,000 and the print-run is 12,500 copies. What should be the sale price if the publisher desires a profit of 5 percent?

SNAP – 2009

(a) Rs.5
(b) Rs.7.5
(c) Rs.8
(d) Rs.8.40
Sol :
Ans : d
@MarkingFactors: 3 1
@SubjectId: 0
@TopicId: 0
@SubTopicId: 0
@Instruction: The following questions are based on the pie-chart given below which gives the expenditure incurred in printing a magazine:

Q.70

If 'water' is called 'food', 'food' is called 'tree' , 'tree' is called 'sky' , 'sky' is called 'wall' , on which of the following does a 'fruit' grow?

SNAP – 2009

(a) Water
(b) Food
(c) Tree
(d) Sky
Sol :
Ans : d
@MarkingFactors: 3 1

@SubjectId: 0
@TopicId: 0
@SubTopicId: 0
@Instruction: For the following questions answer them individually
Q.71
She is a close friend of _____.

SNAP – 2009

(a) my
(b) I
(c) me
(d) mine
Sol :
Ans : d
@MarkingFactors: 3 1
@SubjectId: 0
@TopicId: 0
@SubTopicId: 0
@Instruction: Choose the correct option to fill the blank for correct grammatical use.
Q.72
He took care of her _____ she was restored to health.

SNAP – 2009

(a) when
(b) before
(c) after
(d) till
Sol :
Ans : d
@MarkingFactors: 3 1
@SubjectId: 0
@TopicId: 0
@SubTopicId: 0
@Instruction: Choose the correct option to fill the blank for correct grammatical use.
Q.73
Choose the correct option: The man _____ his appearance completely since then.

SNAP – 2009

(a) is changing
(b) changed
(c) has changed
(d) is changed
Sol :
Ans : c
@MarkingFactors: 3 1
@SubjectId: 0
@TopicId: 0
@SubTopicId: 0
@Instruction: For the following questions answer them individually
Q.74
From the options below, choose the word with the incorrect spelling:

SNAP – 2009

(a) Diarrhea
(b) Diaper
(c) Dichotomy
(d) Dias
Sol :
Ans : d
@MarkingFactors: 3 1
@SubjectId: 0
@TopicId: 0
@SubTopicId: 0
@Instruction: For the following questions answer them individually
Q.75
Choose the word spelt correctly:

SNAP – 2009

(a) superintendant
(b) sieve
(c) alloted
(d) dissipate
Sol :
Ans : d
@MarkingFactors: 3 1
@SubjectId: 0
@TopicId: 0
@SubTopicId: 0
@Instruction: For the following questions answer them individually
Q.76
He lives ___ Bangaluru ___115, Richmond Road.

SNAP – 2009

(a) at - in
(b) in - at
(c) at - on
(d) in - on
Sol :
Ans : b
@MarkingFactors: 3 1
@SubjectId: 0
@TopicId: 0
@SubTopicId: 0
@Instruction: Fill in the blanks with the correct pair of words:
Q.77
'Aurally challenged' is a _____for the _____.

SNAP – 2009

(a) metaphor - blind
(b) euphemism - deaf
(c) simile - disabled
(d) synonym – dumb
Sol :
Ans : b

@MarkingFactors: 3 1
@SubjectId: 0
@TopicId: 0
@SubTopicId: 0
@Instruction: Fill in the blanks with the correct pair of words:
Q.78
If error is a _____, fault is _____.

SNAP – 2009

(a) defect - a mistake
(b) mistake - a defect
(c) slip - an inaccuracy
(d) blunder - to blame
Sol :
Ans : b
@MarkingFactors: 3 1
@SubjectId: 0
@TopicId: 0
@SubTopicId: 0
@Instruction: Fill in the blanks with the correct pair of words:
Q.79
The man has _____ the rules of ethical conduct; he is _____ a beast.

SNAP – 2009

(a) flaunted - literally
(b) ignored - basically
(c) broken - as
(d) flouted - virtually
Sol :
Ans : d
@MarkingFactors: 3 1
@SubjectId: 0
@TopicId: 0
@SubTopicId: 0
@Instruction: Fill in the blanks with the correct pair of words:
Q.80
Part of Australia is known to the natives as The Outback.

SNAP – 2009

(a) inverted commas
(b) semicolon
(c) comma
(d) hyphen
Sol :
Ans : a
@MarkingFactors: 3 1
@SubjectId: 0
@TopicId: 0
@SubTopicId: 0
@Instruction: Which punctuation mark is missing in the following sentences?
Q.81
I know that you want to learn to drive Rima but you are too young.

SNAP – 2009

(a) inverted commas
(b) semicolon
(c) comma
(d) hyphen
Sol :
Ans : c
@MarkingFactors: 3 1
@SubjectId: 0
@TopicId: 0
@SubTopicId: 0
@Instruction: Which punctuation mark is missing in the following sentences?
Q.82
Veracious

SNAP – 2009

(a) False
(b) Varied
(c) Image
(d) Truthful
Sol :
Ans : d
@MarkingFactors: 3 1
@SubjectId: 0
@TopicId: 0
@SubTopicId: 0
@Instruction: Select as option the word closest in meaning to the given word:
Q 83
Perturb

SNAP – 2009

(a) Stipulate
(b) Turn around
(c) Disturb greatly
(d) Compatible
Sol :
Ans : c
@MarkingFactors: 3 1
@SubjectId: 0
@TopicId: 0
@SubTopicId: 0
@Instruction: Select as option the word closest in meaning to the given word:
Q.84
He was a king who ruled his subjects with a high hand.

SNAP – 2009

(a) sympathetically
(b) oppressively
(c) democratically
(d) generously
Sol :
Ans: b

@MarkingFactors: 3 1
@SubjectId: 0
@TopicId: 0
@SubTopicId: 0
@Instruction: Select as option the word closest in meaning to the given word:
Q.85
I racked my brains to solve this difficult problem.

SNAP – 2009

(a) I read a large number of books.
(b) I consulted several people.
(c) I used my commonsense.
(d) I subjected my mind to hard thinking.
Sol :
Ans : d
@MarkingFactors: 3 1
@SubjectId: 0
@TopicId: 0
@SubTopicId: 0
@Instruction: Select as option the word closest in meaning to the given word:
Q.86
I was supposed to give a speech to my English class, but I got cold feet and I didn't go.

SNAP – 2009

(a) My English class-room makes my feet feel too cold.
(b) My feet got cold so I didn't go.
(c) I got too nervous and I didn't go.
(d) It was winter time and I had no socks for my feet.
Sol :
Ans : c
@MarkingFactors: 3 1
@SubjectId: 0
@TopicId: 0
@SubTopicId: 0
@Instruction: Select the most appropriate meaning of the underlined idiomatic phrase:
Q.87
Take care of what u say! You will have to eat your words!

SNAP – 2009

(a) You have no food to eat.
(b) You will have to take back what you have said.
(c) You are not good with your language.
(d) None of the above.
Sol :
Ans : b
@MarkingFactors: 3 1
@SubjectId: 0
@TopicId: 0
@SubTopicId: 0
@Instruction: Select the most appropriate meaning of the underlined idiomatic phrase:
Q.88
Which two sentences convey the same idea?

1) Shouldn't they have checked your tickets?
2) I wonder if they should have checked your tickets.
3) I want to know if they checked your tickets.
4) They should have checked your tickets.

SNAP – 2009

(a) 2, 3
(b) 1, 2
(c) 1, 4
(d) 2, 4
Sol :
Ans : c
@MarkingFactors: 3 1
@SubjectId: 0
@TopicId: 0
@SubTopicId: 0
@Instruction: Select the most appropriate meaning of the underlined idiomatic phrase:
Q.89
He was magnanimous and his benevolence made him give to charity.

SNAP – 2009

(a) mean
(b) cruel
(c) Snobbish
(d) tyrannical
Sol :
Ans : a
@MarkingFactors: 3 1
@SubjectId: 0
@TopicId: 0
@SubTopicId: 0
@Instruction: Select the most appropriate meaning of the underlined idiomatic phrase:
Q.90
Biannual is

SNAP – 2009

(a) once in two years
(b) every year
(c) twice a year
(d) after every two years
Sol :
Ans : c
@MarkingFactors: 3 1
@SubjectId: 0
@TopicId: 0
@SubTopicId: 0
@Instruction: Select the most appropriate meaning of the underlined idiomatic phrase:
Q.91
Choose the odd one out :

SNAP – 2009

(a) temporal
(b) ephemeral

(c) transient
(d) eternal
Sol :
Ans : d
@MarkingFactors: 3 1
@SubjectId: 0
@TopicId: 0
@SubTopicId: 0
@Instruction: For the following questions answer them individually
Q.92
Choose the correct option :
If ‘ inter’ means between as in interstate , ‘intra’ as in intravenous means _____.

SNAP – 2009

(a) into
(b) onto
(c) within
(d) without
Sol :
Ans : c
@MarkingFactors: 3 1
@SubjectId: 0
@TopicId: 0
@SubTopicId: 0
@Instruction: For the following questions answer them individually
Q.93
Match the part of speech (in bold) to their usage(down)

1. Adjective	5. The fire engine came rushing **down** the hill.
2. Preposition	6. He has seen the ups and **downs** of life.
3. Noun	7. **Down** with the tyrant!
4. Verb	8. The porter was hit by the **down** train.

SNAP – 2009

(a) 1-8, 2-5, 3-6, 4-7
(b) 1-6, 2-5, 3-8, 4-7
(c) 1-5, 2-6, 3-7, 4-8
(d) 1-5, 2-7, 3-6, 4-8
Sol :
Ans : a
@MarkingFactors: 3 1
@SubjectId: 0
@TopicId: 0
@SubTopicId: 0
@Instruction: For the following questions answer them individually
Q. 94
Instructions for question. Match the items in the column I with those in column II. Choose the correct answer combination given below.

I	II
1. As deaf as	5. gall
2. As bitter as	6. an eel
3. As unpredictable as	7. a post
4. As slippery as	8. the weather

SNAP – 2009

(a) 1-7, 2-6, 3-8, 4-5
(b) 1-7, 2-5, 3-8, 4-6
(c) 1-8, 2-6, 3-5, 4-7
(d) 1-5, 2-7, 3-6, 4-8
Sol :
Ans : b
@MarkingFactors: 3 1
@SubjectId: 0
@TopicId: 0
@SubTopicId: 0
@Instruction: For the following questions answer them individually
Q.95
Match the part of speech (in bold) to their usage.
ABOVE

1. adjective	5. Rain comes from **above**.
2. adverb	6. His conduct is **above** suspicious.
3. Noun	7. Look **above** the mantel piece.
4. preposition	8. The **above** information is for the public.

SNAP – 2009

(a) 1-8, 2-7, 3-5, 4-6
(b) 1-7, 2-6, 3-5, 4-8
(c) 1-8, 2-5, 3-6, 4-7
(d) 1-6, 2-8, 3-5, 4-7
Sol :
Ans : a
@MarkingFactors: 3 1
@SubjectId: 0
@TopicId: 0
@SubTopicId: 0
@Instruction: For the following questions answer them individually
Q.96
Idli and Sambar/1 make the breakfast/2 in the South./3

SNAP – 2009

(a) 1
(b) 2
(c) 3
(d) 4
Sol :
Ans : b
@MarkingFactors: 3 1
@SubjectId: 0
@TopicId: 0
@SubTopicId: 0
@Instruction: Choose the segment with the error. If there is no error, choose 4
Q.97
Your account should/1 have been credited/2 with three months' interest./3

SNAP – 2009

(a) 1
(b) 2

(c) 3
(d) 4
Sol :
Ans : d
@MarkingFactors: 3 1
@SubjectId: 0
@TopicId: 0
@SubTopicId: 0
@Instruction: Choose the segment with the error. If there is no error, choose 4
Q.98
Idli and Sambar/1 make the breakfast/2 in the South./3

SNAP – 2009

(a) 1
(b) 2
(c) 3
(d) 4
Ans : b
@MarkingFactors: 3 1
@SubjectId: 0
@TopicId: 0
@SubTopicId: 0
@Instruction: Choose the segment with the error. If there is no error, choose 4
Q.99
1. Can you imagine his forgetting his own birthday?
2. Can you imagine him forgetting his own birthday?

SNAP – 2009

(a) if the first sentence is correct
(b) if the second sentence is correct
(c) if both sentences are correct
(d) if both sentences are wrong.
Sol :
Ans : b
@MarkingFactors: 3 1
@SubjectId: 0
@TopicId: 0
@SubTopicId: 0
@Instruction: Choose
Q.100
1. Recently I read about a unique wedding that took place in the newspaper.
2. Recently I read in the newspaper about a unique wedding that took place.

SNAP – 2009

(a) if the first sentence is correct
(b) if the second sentence is correct
(c) if both sentences are correct
(d) if both sentences are wrong.
Sol :
Ans : b
@MarkingFactors: 3 1
@SubjectId: 0

@TopicId: 0
@SubTopicId: 0
@Instruction: Choose
Q.101
Complete the given sentence by choosing the correct phrase.
You cannot succeed unless

SNAP – 2009

(a) you do not work hard.
(b) you shall not work hard.
(c) you will work hard.
(d) you work hard.
Sol :
Ans : d
@MarkingFactors: 3 1
@SubjectId: 0
@TopicId: 0
@SubTopicId: 0
@Instruction: For the following questions answer them individually
Q.102
Re-arrange the scrambled segments in logical order to make a complete sentence.
1. to place where more opportunities are available
2. and so there is a great demand for English
3. for professional and economic growth
4. because it takes one outside one's own community
5. English is language of opportunities

SNAP – 2009

(a) 1, 2, 5, 3, 4
(b) 5, 4, 1, 3, 2
(c) 3, 1, 4, 2, 5
(d) 2, 1, 3, 5, 4
Sol :
Ans : b
@MarkingFactors: 3 1
@SubjectId: 0
@TopicId: 0
@SubTopicId: 0
@Instruction: For the following questions answer them individually
Q. 103
Choose the best construction:

SNAP – 2009

(a) If you would have taken care you wouldn't have got typhoid.
(b) If you took care you wouldn't have got typhoid.
(c) If you take care you wouldn't have got typhoid.
(d) If you had taken care you wouldn't have got typhoid.
Sol :
Ans : d
@MarkingFactors: 3 1
@SubjectId: 0
@TopicId: 0

@SubTopicId: 0
@Instruction: For the following questions answer them individually
Q.104
At times, we are all _____ to be mistaken.

SNAP – 2009

(a) apt
(b) likely
(c) considered
(d) able
Sol :
Ans: b
@MarkingFactors: 3 1
@SubjectId: 0
@TopicId: 0
@SubTopicId: 0
@Instruction: Choose the correct option.
Q.105
He hardly cares, _____?

SNAP – 2009

(a) does he
(b) doesn't he
(c) will he
(d) won't he
Sol :
Ans : a
@MarkingFactors: 3 1
@SubjectId: 0
@TopicId: 0
@SubTopicId: 0
@Instruction: Choose the correct option.
Q.106
As proud as a peacock.

SNAP – 2009

(a) Metaphor
(b) Simile
(c) Apostrophe
(d) Epigram
Sol :
Ans : b
@MarkingFactors: 3 1
@SubjectId: 0
@TopicId: 0
@SubTopicId: 0
@Instruction: Identify the figures of speech in the following sentences:
Q.107
Death lays his icy hand on kings.

SNAP – 2009

(a) Personification
(b) Exclamation

(c) Simile
(d) Anticlimax
Sol :
Ans : a
@MarkingFactors: 3 1
@SubjectId: 0
@TopicId: 0
@SubTopicId: 0
@Instruction: Identify the figures of speech in the following sentences:
Q.108
The "Frozen Feelings" being talked about are about

SNAP – 2009

(a) negative childhood experiences
(b) childhood learning patterns
(c) inability to learn as an adult
(d) none of the above.
Sol:
Ans : a
@MarkingFactors: 3 1
@SubjectId: 0
@TopicId: 0
@SubTopicId: 0
@Instruction: Read the passage carefully and answer within the context.
"A way to deal with frozen feelings"
Every child experiences all that happens around him with total awareness. In the first seven years the child's brain is like a sponge, taking in all sensory inputs and building his idea of his surroundings. As long as the environment is safe, the child learns with incredible speed. However, when the environment is scary or stressful, the child unlearns past learning just as rapidly.
In the early years of every child's life, whenever there is shock, violence, fear or pain, these intense emotions are imprinted deeply into memory. Whenever the same activity or situation is repeated, the nervous system and body subconsciously re-experience the memory of that trauma.
Any emotional situation that takes us out of the present and into the past means that whenever the same kind of emotion crops up later in our life we return to the past for our reference point. If that point was at age three, we find ourselves behaving like a three-year-old. We feel childish and we behave childishly. Our feelings are the cause of this 'glitch' in our learning process. We know we should be able to make a positive change, but that doesn't change anything.
The process of change need not be traumatic. We couldn't have done any better because we didn't know how to. But we should realise that was then and this is now! We can choose to choose again. It's up to us. It's our movie!
Q.109
A 'glitch' is

SNAP – 2009

(a) a ditch
(b) uneasy emotions
(c) sudden malfunction or breakdown
(d) learning patterns

Sol :
Ans: c
@MarkingFactors: 3 1
@SubjectId: 0
@TopicId: 0
@SubTopicId: 0
@Instruction: Read the passage carefully and answer within the context.
"A way to deal with frozen feelings"
Every child experiences all that happens around him with total awareness. In the first seven years the child's brain is like a sponge, taking in all sensory inputs and building his idea of his surroundings. As long as the environment is safe, the child learns with incredible speed. However, when the environment is scary or stressful, the child unlearns past learning just as rapidly.
In the early years of every child's life, whenever there is shock, violence, fear or pain, these intense emotions are imprinted deeply into memory. Whenever the same activity or situation is repeated, the nervous system and body subconsciously re-experience the memory of that trauma.
Any emotional situation that takes us out of the present and into the past means that whenever the same kind of emotion crops up later in our life we return to the past for our reference point. If that point was at age three, we find ourselves behaving like a three-year-old. We feel childish and we behave childishly. Our feelings are the cause of this 'glitch' in our learning process. We know we should be able to make a positive change, but that doesn't change anything.
The process of change need not be traumatic. We couldn't have done any better because we didn't know how to. But we should realise that was then and this is now! We can choose to choose again. It's up to us. It's our movie!
Q.110
Identify the correct sentence, based on the paragraph

SNAP – 2009

(a) The process of change needs to be traumatic.
(b) We feel childish and we behave childishly.
(c) Both sentences are incorrect.
(d) Both the sentences are correct.
Sol :
Answer: b
@MarkingFactors: 3 1
@SubjectId: 0
@TopicId: 0
@SubTopicId: 0
@Instruction: Read the passage carefully and answer within the context.
"A way to deal with frozen feelings"
Every child experiences all that happens around him with total awareness. In the first seven years the child's brain is like a sponge, taking in all sensory inputs and building his idea of his surroundings. As long as the environment is safe, the child learns with incredible speed. However, when the environment is scary or stressful, the child unlearns past learning just as rapidly.
In the early years of every child's life, whenever there is shock, violence, fear or pain, these intense emotions are imprinted deeply into memory. Whenever the same activity

or situation is repeated, the nervous system and body subconsciously re-experience the memory of that trauma.
Any emotional situation that takes us out of the present and into the past means that whenever the same kind of emotion crops up later in our life we return to the past for our reference point. If that point was at age three, we find ourselves behaving like a three-year-old. We feel childish and we behave childishly. Our feelings are the cause of this 'glitch' in our learning process. We know we should be able to make a positive change, but that doesn't change anything.
The process of change need not be traumatic. We couldn't have done any better because we didn't know how to. But we should realise that was then and this is now! We can choose to choose again. It's up to us. It's our movie!
Q.111
Dendrochronology is

SNAP – 2009

(a) The method of scientific dating based on the analysis of tree-ring growth patterns.
(b) A core sample from the accumulation of snow and ice over many years that have re-crystallized and have trapped air bubbles from previous time periods.
(c) is the study of glaciers or more generally ice and natural phenomena that involve ice.
(d) The scientific study of landforms and the processes that shape them.
Sol :
Ans : a
@MarkingFactors: 3 1
@SubjectId: 0
@TopicId: 0
@SubTopicId: 0
@Instruction: For the following questions answer them individually
Q.112
Which company launched the first mobile phone operation in India?

SNAP – 2009

(a) Bharti Airtel
(b) Essar
(c) Max Touch
(d) Modi Telstra
Sol:
Ans: d
@MarkingFactors: 3 1
@SubjectId: 0
@TopicId: 0
@SubTopicId: 0
@Instruction: For the following questions answer them individually
Q.113
Which is the longest running English language TV cartoon in history, first launched by Warner Brothers in 1969 exclusively for television, and is now popular fare on the Cartoon Network?

SNAP – 2009

(a) Scooby Doo
(b) Tom and Jerry
(c) Popeye
(d) Johnny Bravo

Sol :
Ans : e
@MarkingFactors: 3 1
@SubjectId: 0
@TopicId: 0
@SubTopicId: 0
@Instruction: For the following questions answer them individually
Q.114
The expansion for BIFR, in the context of the Indian Industry is:

SNAP – 2009

(a) Board for Industrial and Financial Reconstruction
(b) Bureau for Industrial and Financial Reconstruction
(c) Board for Investment and Financial Reconstruction
(d) Bureau for Investment and Financial Reconstruction
Sol :
Ans : a
@MarkingFactors: 3 1
@SubjectId: 0
@TopicId: 0
@SubTopicId: 0
@Instruction: For the following questions answer them individually
Q.115
What is Ekistics?

SNAP – 2009

(a) The water sports related study
(b) The science of Body Mass
(c) The art of card tricks
(d) The science of human settlements
Sol :
Ans : d
@MarkingFactors: 3 1
@SubjectId: 0
@TopicId: 0
@SubTopicId: 0
@Instruction: For the following questions answer them individually
Q.116
What is Red Herring in an IPO?

SNAP – 2009

(a) Prospectus
(b) Submission of Form
(c) Funds Generated during IPO
(d) Minimum Offer per Share
Sol :
Ans: a
@MarkingFactors: 3 1
@SubjectId: 0
@TopicId: 0
@SubTopicId: 0
@Instruction: For the following questions answer them individually

Q.117
Eight O'clock Coffee, a US based coffee marketer, is a group company of

SNAP – 2009

(a) Tata
(b) ITC
(c) Britannia
(d) Unilever
Sol :
Ans : a
@MarkingFactors: 3 1
@SubjectId: 0
@TopicId: 0
@SubTopicId: 0
@Instruction: For the following questions answer them individually
Q.118
Bio-diesel is extracted from the following plant:

SNAP – 2009

(a) Hibiscus
(b) Aloe Vera
(c) Jatropha
(d) Chamomile
Sol:
Ans : c
@MarkingFactors: 3 1
@SubjectId: 0
@TopicId: 0
@SubTopicId: 0
@Instruction: For the following questions answer them individually
Q.119
Which woman tennis player won the maximum number of Grand Slam singles titles in the history of tennis?

SNAP – 2009

(a) Steffi Graf
(b) Martina Navratilova
(c) Billi Jean King
(d) Margaret Court
Sol :
Ans : d
@MarkingFactors: 3 1
@SubjectId: 0
@TopicId: 0
@SubTopicId: 0
@Instruction: For the following questions answer them individually
Q.120
What is the nickname of New York city?

SNAP – 2009

(a) Big Sweet Lime
(b) Big Apple
(c) Big Grape

(d) None of the above
Sol :
Answer: B
@MarkingFactors: 3 1
@SubjectId: 0
@TopicId: 0
@SubTopicId: 0
@Instruction: For the following questions answer them individually
Q.121
Which was the first Indian company to be listed in NASDAQ?

SNAP – 2009

(a) TCS
(b) Wipro
(c) Infosys
(d) Cognizant
Sol :
Answer: C
@MarkingFactors: 3 1
@SubjectId: 0
@TopicId: 0
@SubTopicId: 0
@Instruction: For the following questions answer them individually
Q.122
"TAREGNA" - a village in Bihar was in the news because of

SNAP – 2009

(a) Rahul Gandhi's election campaign
(b) Viewing of the solar eclipse
(c) A visit by Hillary Clinton
(d) The Naxal massacre of tribals
Sol :
Ans : b
@MarkingFactors: 3 1
@SubjectId: 0
@TopicId: 0
@SubTopicId: 0
@Instruction: For the following questions answer them individually
Q.123
The driver for Formula One's Force India Team is

SNAP – 2009

(a) Mark Webber
(b) Adrian Sutil
(c) Felipe Massa
(d) Jensen Button
Sol :
Ans : b
@MarkingFactors: 3 1
@SubjectId: 0
@TopicId: 0
@SubTopicId: 0

@Instruction: For the following questions answer them individually
Q.124
(MDRT) - Million Dollar Round Table consists of

SNAP – 2009

(a) World's richest industrialists
(b) World's most powerful golfers
(c) Global Association of Life Insurance professionals
(d) World's richest sports persons
Sol :
Ans : c
@MarkingFactors: 3 1
@SubjectId: 0
@TopicId: 0
@SubTopicId: 0
@Instruction: For the following questions answer them individually
Q.125
Who declares the "Credit Policy" of India?

SNAP – 2009

(a) The Finance Ministry
(b) Reserve Bank of India
(c) The Commerce Ministry
(d) The Indian Bank's Association
Sol :
Ans : b
@MarkingFactors: 3 1
@SubjectId: 0
@TopicId: 0
@SubTopicId: 0
@Instruction: For the following questions answer them individually
Q.126
Name of the body which regulates the stock Exchanges in India is

SNAP – 2009

(a) CBI
(b) CID
(c) SHCIL
(d) SEBI
Sol :
Ans : d
@MarkingFactors: 3 1
@SubjectId: 0
@TopicId: 0
@SubTopicId: 0
@Instruction: For the following questions answer them individually
Q.127
Rafflesia arnoldii is its botanical name and it holds a world record in the plant world. What's the record?

SNAP – 2009

(a) Tallest cacti
(b) Largest bloom

(c) Longest surviving tree
(d) Smallest plant
Sol :
Ans : b
@MarkingFactors: 3 1
@SubjectId: 0
@TopicId: 0
@SubTopicId: 0
@Instruction: For the following questions answer them individually
Q.128
Temujin was a famous historical character of the world, but we know him by a different name. Which one?

SNAP – 2009

A Babur
B Genghis Khan
C Kublai Khan
D Emperor Nero
Sol :
Ans: b
@MarkingFactors: 3 1
@SubjectId: 0
@TopicId: 0
@SubTopicId: 0
@Instruction: For the following questions answer them individually
Q.129
What is Short Selling in stock market lingo?

SNAP – 2009

(a) Selling the shares which you do not own.
(b) Selling a share after owning it for a short period of time.
(c) Selling all the shares in your booty which are not productive.
(d) Selling of shares which are quoted for a short period of time.
Sol :
Ans : a
@MarkingFactors: 3 1
@SubjectId: 0
@TopicId: 0
@SubTopicId: 0
@Instruction: For the following questions answer them individually
Q.130
Mahatma Gandhi was nominated for the Nobel Peace prize for the first time in the year 1937 and last time in the year 1948. How many times in between these two years was he nominated?

SNAP – 2009

(a) 1
(b) 3
(c) 2
(d) 0
Sol :
Ans : b

@MarkingFactors: 3 1
@SubjectId: 0
@TopicId: 0
@SubTopicId: 0
@Instruction: For the following questions answer them individually
Q.131
Which organization instituted the Nobel Prize in Economics?

SNAP – 2009

(a) Svenska Handelsbanken
(b) International Monetary Fund
(c) Economics Department of Oxford University
(d) Sveriges Riksbank
Sol :
Ans : d
@MarkingFactors: 3 1
@SubjectId: 0
@TopicId: 0
@SubTopicId: 0
@Instruction: For the following questions answer them individually
Q.132
Film stars have been endorsing Lux beauty soap since ages. Who was the first actress of Bollywood to do so?

SNAP – 2009

(a) Madhubala
(b) Leela Naidu
(c) Suraiya
(d) Leela Chitnis
Sol :
Ans : d
@MarkingFactors: 3 1
@SubjectId: 0
@TopicId: 0
@SubTopicId: 0
@Instruction: For the following questions answer them individually
Q.133
India's interstate cricket tournament is named after Kumar Shri Ranjitsinghji Vibhaji Jadeja or in short Ranji, the great cricket legend.
He played his cricket in England and also played for English national team. Which county he used to play for in the league cricket of England?

SNAP – 2009

(a) Sussex
(b) Essex
(c) Somerset
(d) Surrey
Sol :
Ans : a
@MarkingFactors: 3 1
@SubjectId: 0
@TopicId: 0

@SubTopicId: 0
@Instruction: For the following questions answer them individually
Q.134
As a practice, all major states' capitals have offices of Reserve Bank of India with only one exception. Which city of India has an office of RBI without being a state capital?

SNAP – 2009

(a) Pune
(b) Allahabad
(c) Baroda
(d) Nagpur
Sol :
Ans : d
@MarkingFactors: 3 1
@SubjectId: 0
@TopicId: 0
@SubTopicId: 0
@Instruction: For the following questions answer them individually
Q.135
This distinguished Indian was born on 28th December 1937 in Surat. He has completed the Advanced Management Program at Harvard Business School, USA. He turned down a job offer from IBM to join his family business and today he is one the top business leaders of India. Name the tycoon.

SNAP – 2009

(a) Ratan Tata
(b) Anil Ambani
(c) Azim Premji
(d) Anand Mahindra
Sol :
Ans : a
@MarkingFactors: 3 1
@SubjectId: 0
@TopicId: 0
@SubTopicId: 0
@Instruction: For the following questions answer them individually
Q.136
It's known to be used in Egypt in 3000 BC, but its name had been derived from an old French expression. It is made from the fermentation of ethanol in a process that yields its key ingredient, ethanoic acid. What is it?

SNAP – 2009

(a) Tabasco Sauce
(b) Phenol
(c) Vinegar
(d) Soya Sauce
Sol:
Ans : c
@MarkingFactors: 3 1
@SubjectId: 0
@TopicId: 0
@SubTopicId: 0

@Instruction: For the following questions answer them individually
Q.137
The name of this Japanese company literally means “three diamonds”. Which one?

SNAP – 2009

(a) Sanyo
(b) Mutsuhito
(c) Mitsubishi
(d) Suzuki
Sol :
Ans : c
@MarkingFactors: 3 1
@SubjectId: 0
@TopicId: 0
@SubTopicId: 0
@Instruction: For the following questions answer them individually
Q.138
Who were the first twins to play test cricket?

SNAP – 2009

(a) Merv and Kim Hughes
(b) Ian and Greg Chappell
(c) Surinder and Mohinder Amarnath
(d) Steve and Mark Waugh
Sol :
Ans : d
@MarkingFactors: 3 1
@SubjectId: 0
@TopicId: 0
@SubTopicId: 0
@Instruction: For the following questions answer them individually
Q.139
Which country has the largest rail network in the world?

SNAP – 2009

(a) India
(b) China
(c) U.S.A
(d) U.K.
Sol :
Ans : c
@MarkingFactors: 3 1
@SubjectId: 0
@TopicId: 0
@SubTopicId: 0
@Instruction: For the following questions answer them individually
Q.140
Who won the 2009 French open tennis ladies title?

SNAP – 2009

(a) Svetlana Kuznetsova
(b) Kristina Mladenovic
(c) Maria Sharapova

(d) Venus Williams
Sol :
Ans : a
@MarkingFactors: 3 1
@SubjectId: 0
@TopicId: 0
@SubTopicId: 0
@Instruction: For the following questions answer them individually
Q.141
Who invented the microchip?

SNAP – 2009

(a) Robert Noyce and Jack Kilby
(b) Larry Page and Sergey Brin
(c) Sabeer Bhatia
(d) Gordon Moore & Robert Noyce
Sol :
Ans : a
@MarkingFactors: 3 1
@SubjectId: 0
@TopicId: 0
@SubTopicId: 0
@Instruction: For the following questions answer them individually
Q.142
Which is the largest landlocked country in the world?

SNAP – 2009

(a) Switzerland
(b) China
(c) Kazakhstan
(d) Mongolia
Sol :
Ans : c
@MarkingFactors: 3 1
@SubjectId: 0
@TopicId: 0
@SubTopicId: 0
@Instruction: For the following questions answer them individually
Q.143
Which country makes Panama hats?

SNAP – 2009

(a) Ecuador
(b) Panama
(c) Cuba
(d) Bolivia
Sol :
Ans : a
@MarkingFactors: 3 1
@SubjectId: 0
@TopicId: 0
@SubTopicId: 0

@Instruction: For the following questions answer them individually
Q.144
Who was the Prime Minister of India when the 42nd Amendment Bill bringing in the changes in the Constitution was passed?

SNAP – 2009

(a) Rajiv Gandhi
(b) V.P. Singh
(c) Indira Gandhi
(d) Morarji Desai
Sol :
Ans : c
@MarkingFactors: 3 1
@SubjectId: 0
@TopicId: 0
@SubTopicId: 0
@Instruction: For the following questions answer them individually
Q.145
Which one of the following planets lost its planet status recently?

SNAP – 2009

(a) Moon
(b) Neptune
(c) Pluto
(d) Saturn
Sol :
Ans : c
@MarkingFactors: 3 1
@SubjectId: 0
@TopicId: 0
@SubTopicId: 0
@Instruction: For the following questions answer them individually
Q.146
One barrel of oil is approximately equivalent to how many litres?

SNAP – 2009

(a) 200
(b) 150
(c) 120
(d) 160
Sol :
Ans : d
@MarkingFactors: 3 1
@SubjectId: 0
@TopicId: 0
@SubTopicId: 0
@Instruction: For the following questions answer them individually
Q.147
Five year plans in India are finally approved by the :

SNAP – 2009

(a) Union Cabinet
(b) President on the advice of prime minister

(c) National Development Council
(d) Planning commission
Sol :
Ans : c
@MarkingFactors: 3 1
@SubjectId: 0
@TopicId: 0
@SubTopicId: 0
@Instruction: For the following questions answer them individually
Q.148
Many a time we read in the newspapers about Southern Cone of South America which includes Argentina, Chile, Paraguay, Uruguay and Peru. Which is the most spoken language of this geographical area?

SNAP – 2009

(a) Portuguese
(b) Spanish
(c) French
(d) English
Sol :
Ans : b
@MarkingFactors: 3 1
@SubjectId: 0
@TopicId: 0
@SubTopicId: 0
@Instruction: For the following questions answer them individually
Q.149
Which one of the following is not a member of the organization of petroleum exporting countries (OPEC)?

SNAP – 2009

(a) Algeria
(b) Brazil
(c) Ecuador
(d) Nigeria
Sol:
Ans : b
@MarkingFactors: 3 1
@SubjectId: 0
@TopicId: 0
@SubTopicId: 0
@Instruction: For the following questions answer them individually
Q.150
Who invented the 'computer laptop'?

SNAP – 2009

(a) Arthur Wynna - USA
(b) Q. Daimler - Germany
(c) Sinclair - Britain
(d) None of the above
Sol :
Ans : d

@MarkingFactors: 3 1
@SubjectId: 0
@TopicId: 0
@SubTopicId: 0
@Instruction: For the following questions answer them individually